8e année - maths

Révision : Aire et Volume

1.) Trouve le périmètre (ou circonférence) :

a)

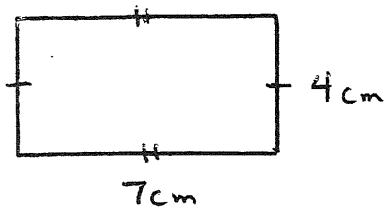

b)

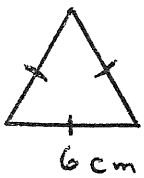

c)

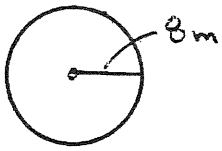

2.) Trouve l'aire des figures (arrondis au dixième près) :

a)

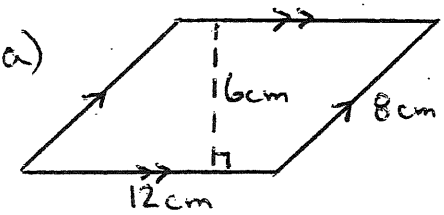

b)

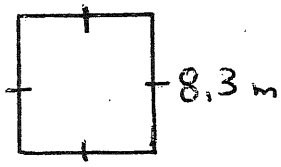

c)

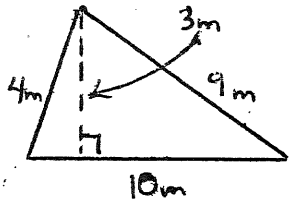

d)

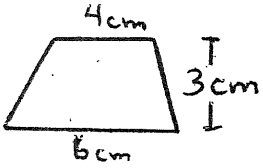

e)

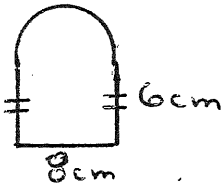

3.) Trace le développement pour ces prismes :

a)

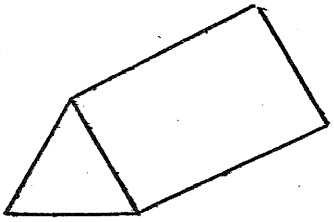

b)

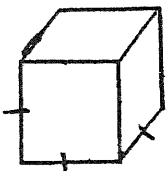

c)

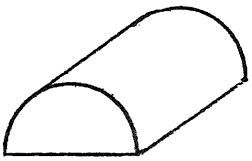

Printed by djrogers at 27-Apr-2021 9:20:27 AM from X:70-00208

4.) Trouve l'aire et le volume des prismes suivants :

a)

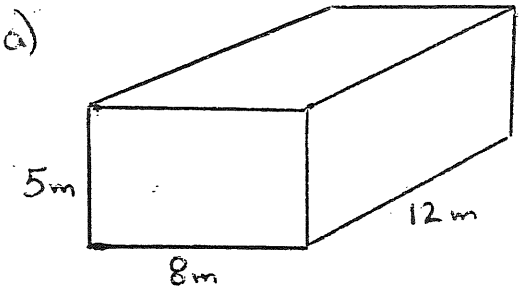

b)

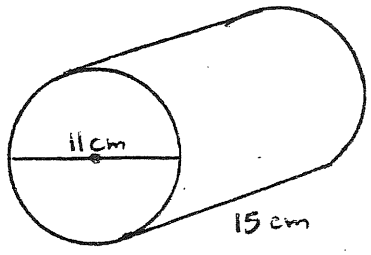

c)

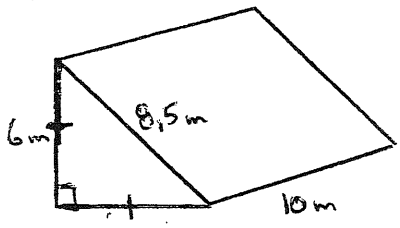

d)

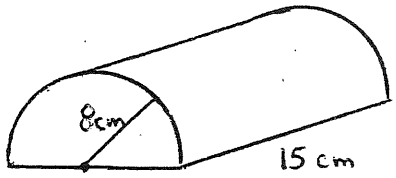

Printed by dgilgreat on 27-Apr-2021 8:20:27 AM from X570-00208